Balanced and Unbalanced Forces

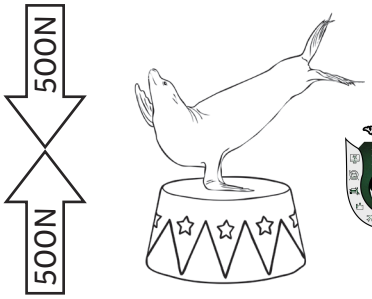

- In box a below each diagram, write whether the forces acting overall are balanced or unbalanced.
- In box b below each diagram, write either the direction the object will move or whether it will remain stationary.
- Label the arrows in each diagram with the name of the force which is acting.

REGENT STUDIES
Focused education on life's walk!
www.regentstudies.com

a.
b.

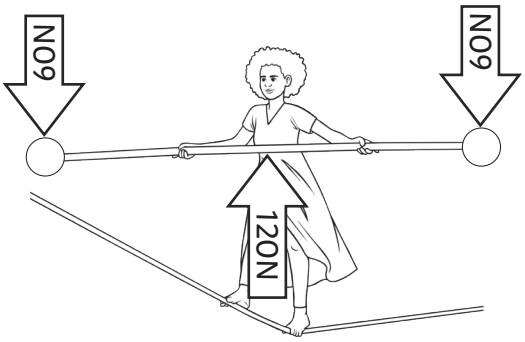

a.
b.

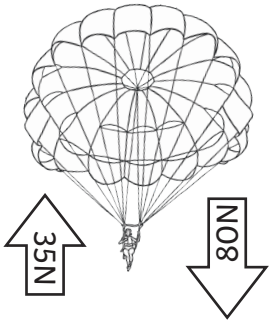

a.
b.

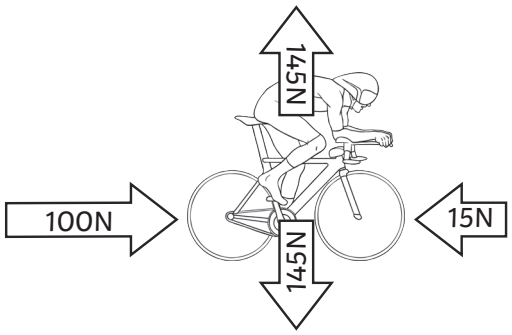

a.
b.

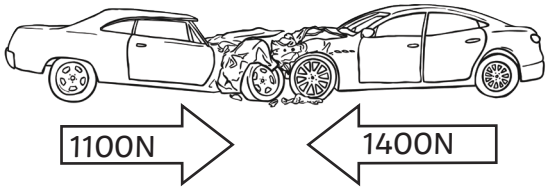

a.
b.

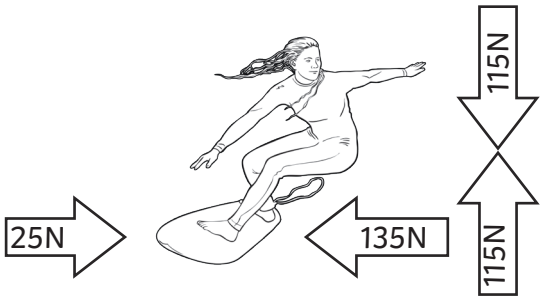

a.
b.